Comprehensive Chess Course, Volume II
Lesson 12 Homework
Test One

672

White to play and draw.

673

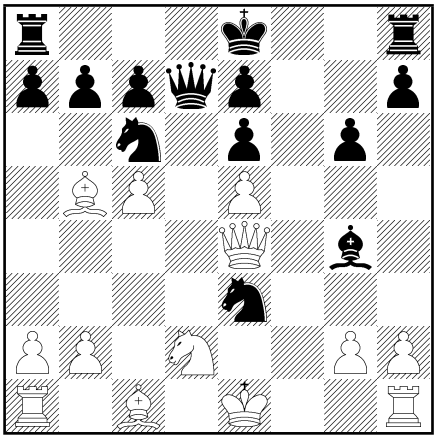

Black to play. Can he avoid losing a piece? How, or why not?

674

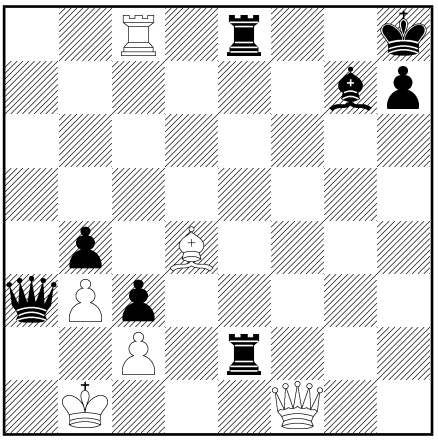

White to play and mate in two moves.

675

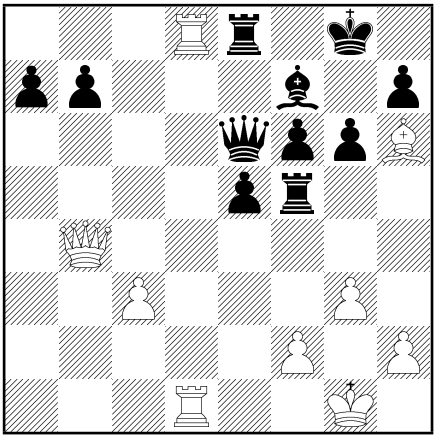

Black to play resigned. Why?

676

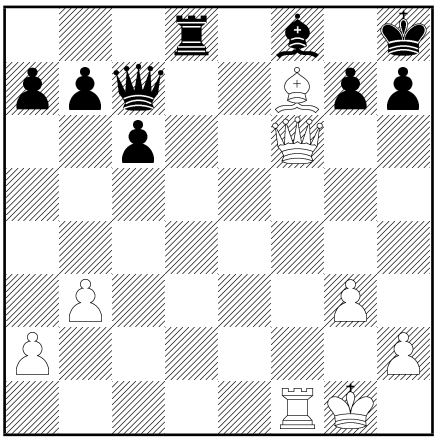

White to play. Find his strongest continuation.

677

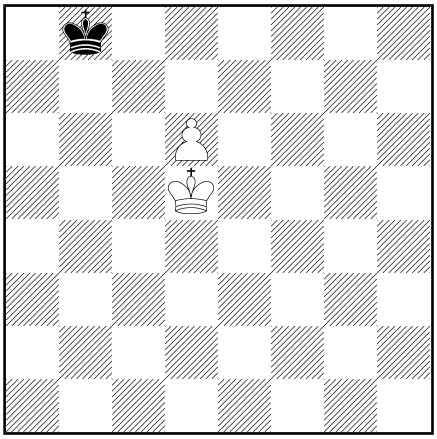

How does white queen his pawn if it is his turn to play? And if it is black's turn?

678

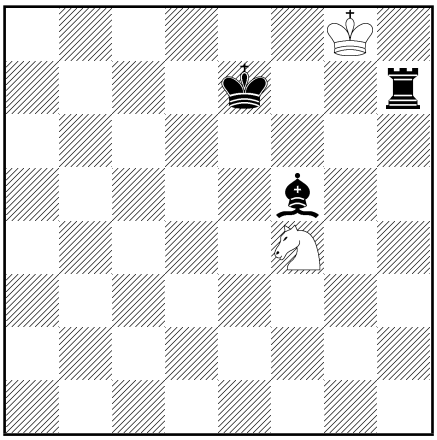

White to play and draw.

680

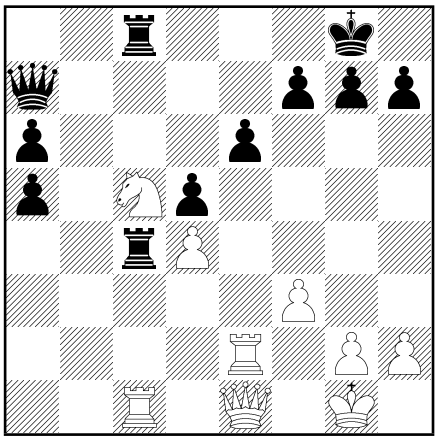

Black to play and win a piece.

679

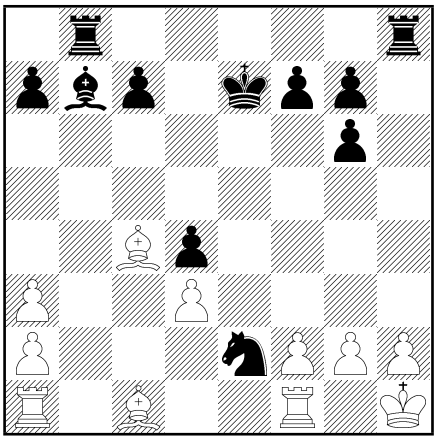

White to play. Why did he resign?

681

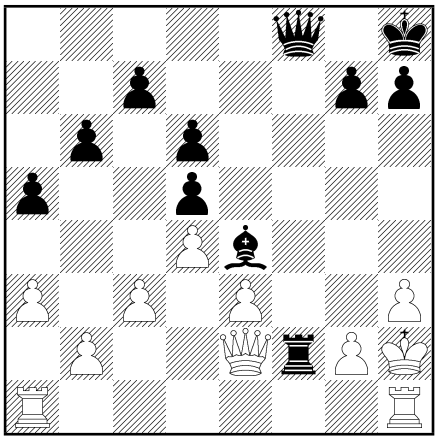

White to play. Find the strongest continuation.

682

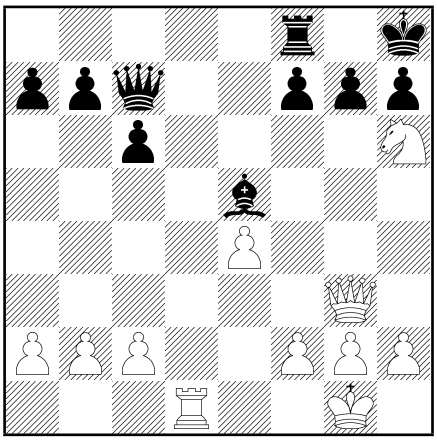

White to play and win a piece.

683

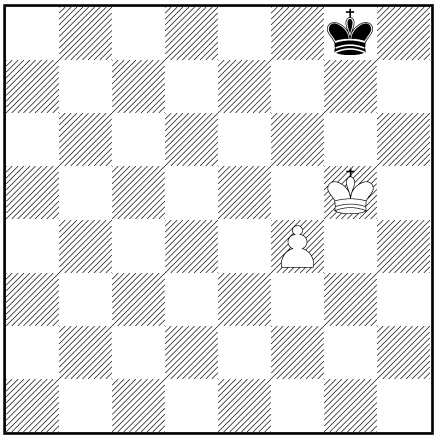

White to play and queen his pawn. Can black save himself if it is his move?

684

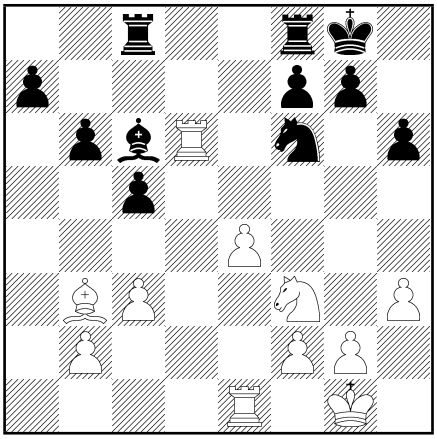

Black to play. Can he win the pawn on e4?

685

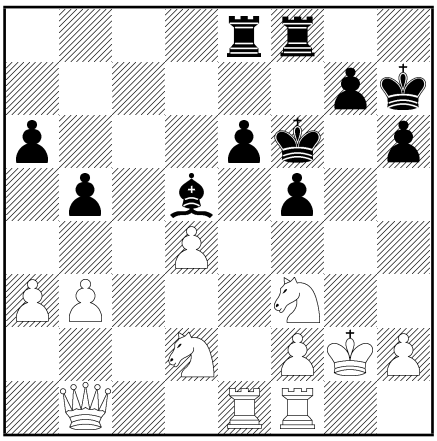

Black to play and win a piece.

686

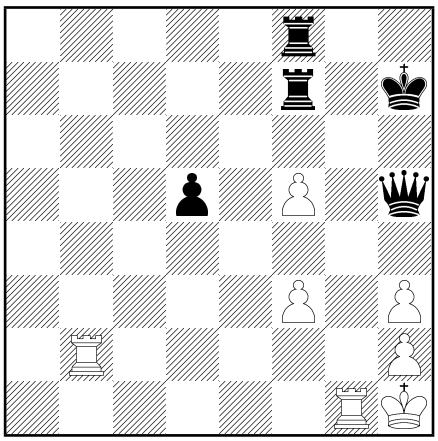

White to play and win a piece.

687

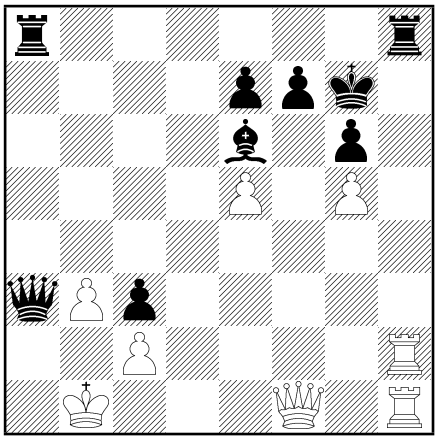

White to play and mate in three moves.

688

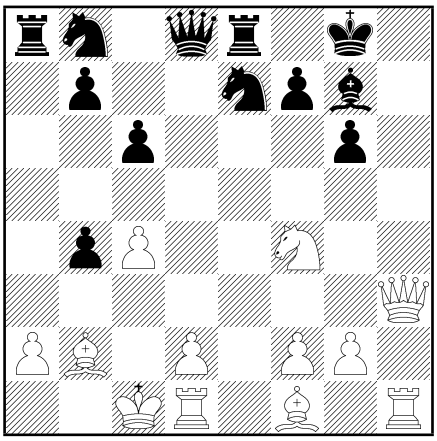

Is ... Bg7xd4 a good move?

689

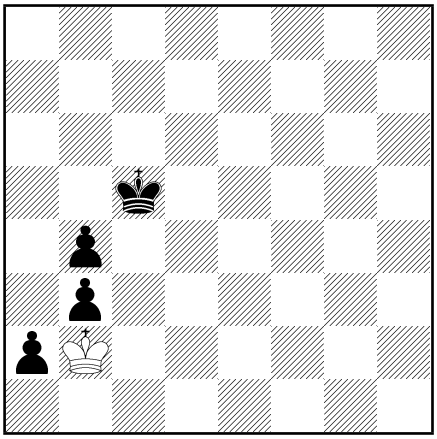

Black to play and queen a pawn.

690

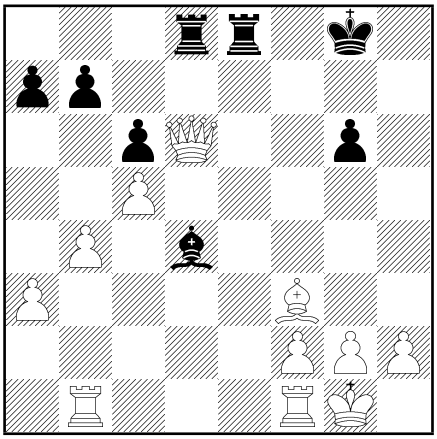

White to play and win a piece.

691

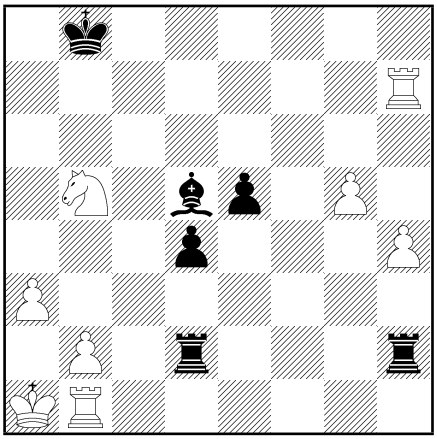

Is ... Bd5-e4 (double attack) a good move?

692

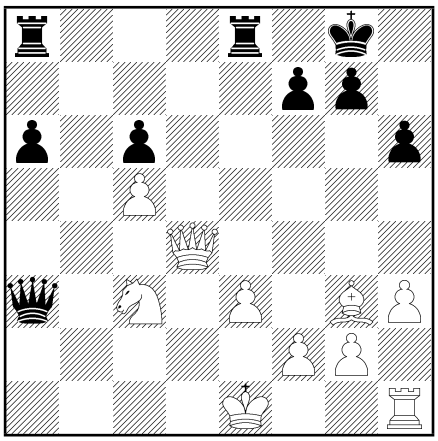

Black to play and win a piece.

693

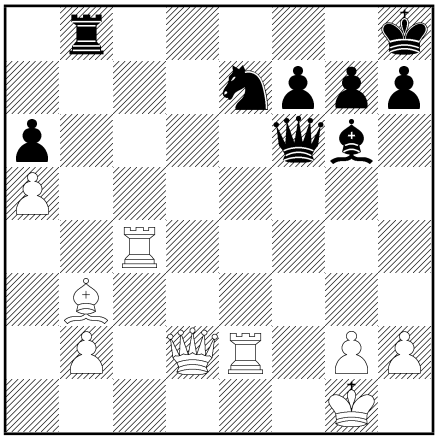

White to play. Find the strongest continuation.

694

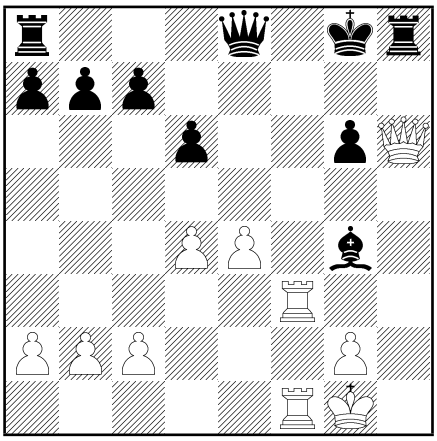

White to play and mate in three moves.

695

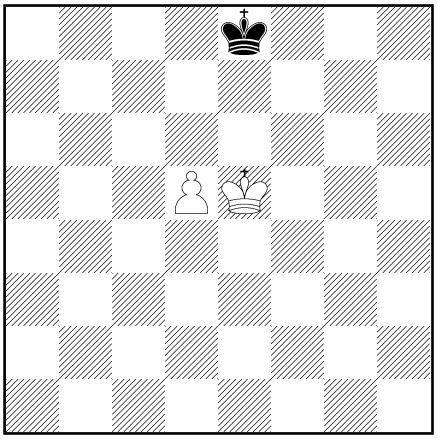

White to play and queen his pawn. Can Black save himself if it is his turn to play?

696

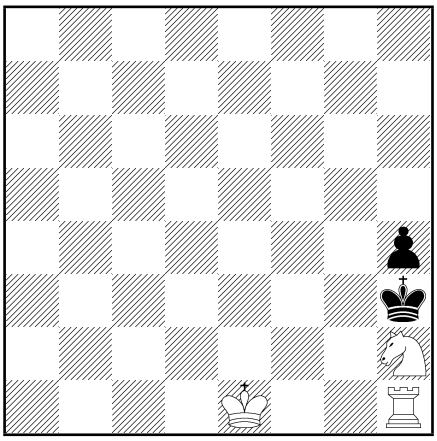

White to play and mate in two moves. (The White King and Rook have not moved in the game so far.)

697

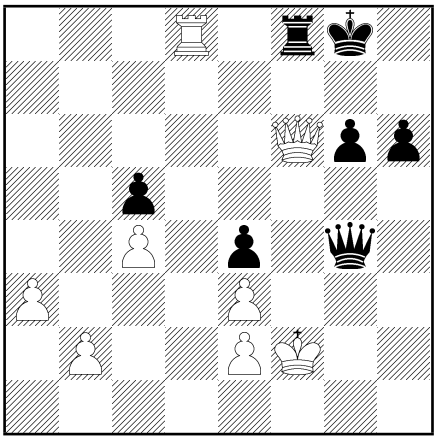

Black to play and win a piece.

698

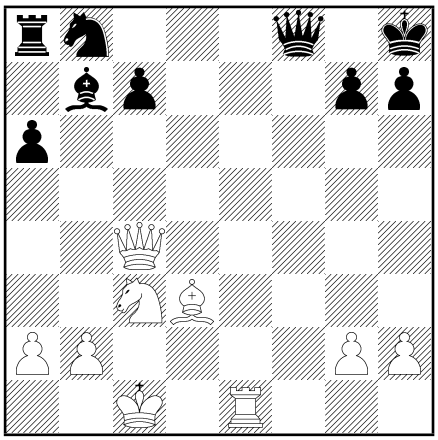

White to play and win a piece.

699

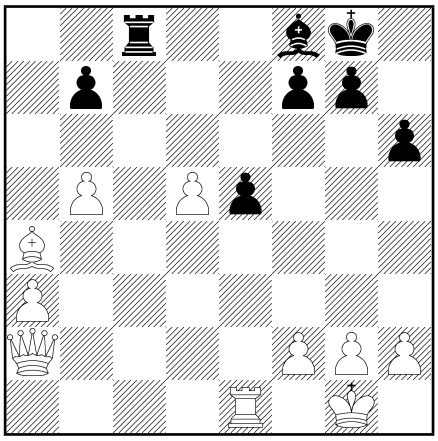

Black to play and win a piece.

700

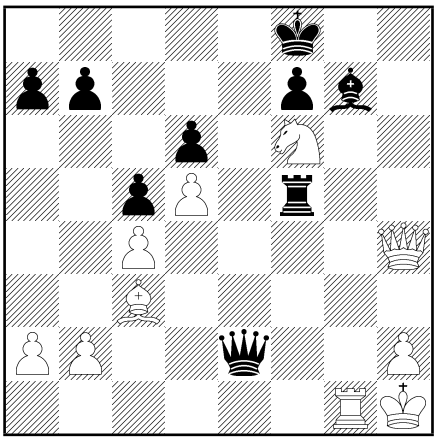

White to play and mate in three moves.

701

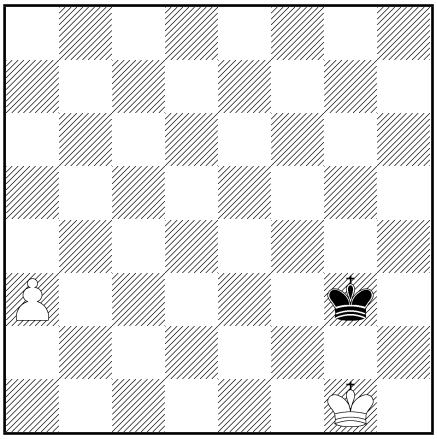

White to play. Can he Queen his pawn? Can Black stop the pawn if it is his turn to play?

702

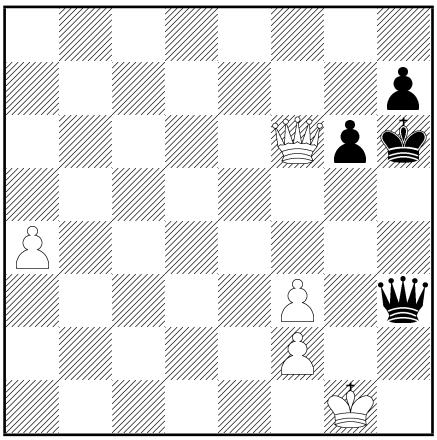

Black to play. What is his strongest continuation?

703

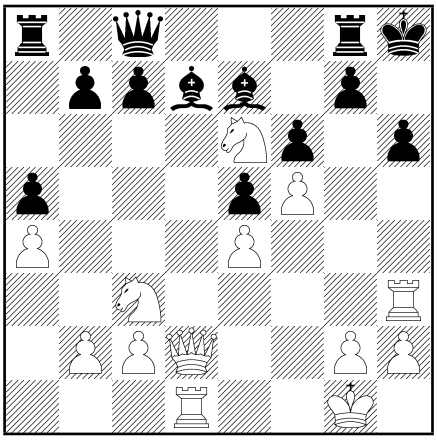

Black to play. Why did he resign?

704

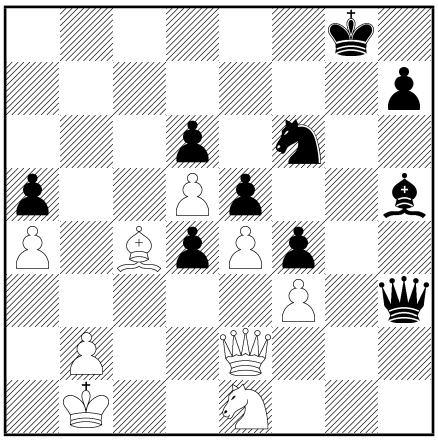

Black to play and win a pawn.

705

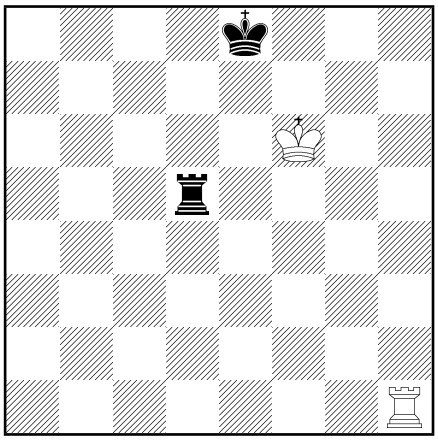

White to play and win a Rook.

706

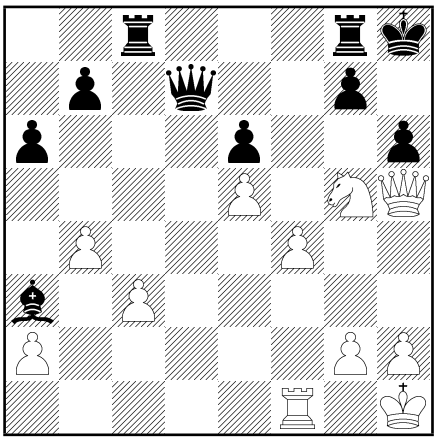

White to play and mate in two moves.

707

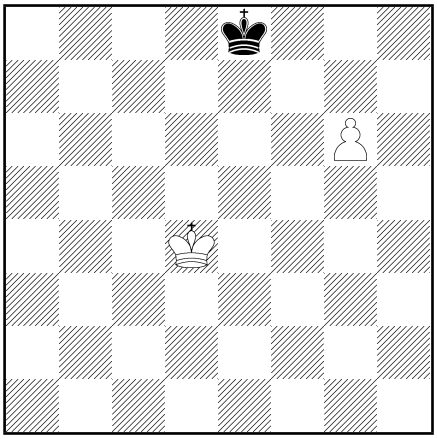

White to play and queen his pawn.

708

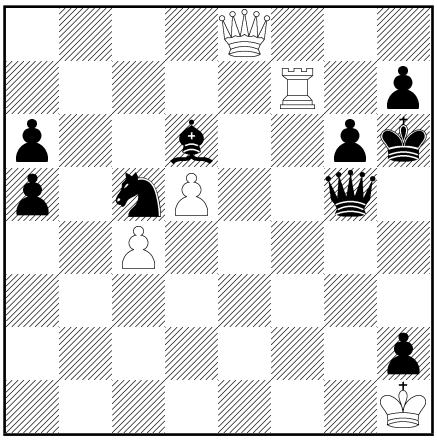

White to play and draw.

710

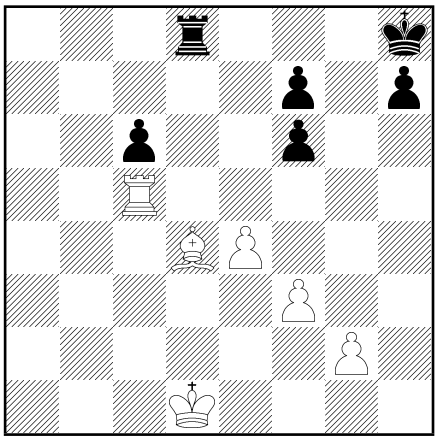

White to play. How can he avoid losing a piece?

709

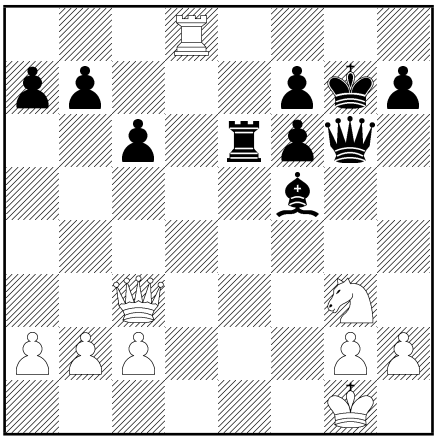

White to play and win a piece.

711

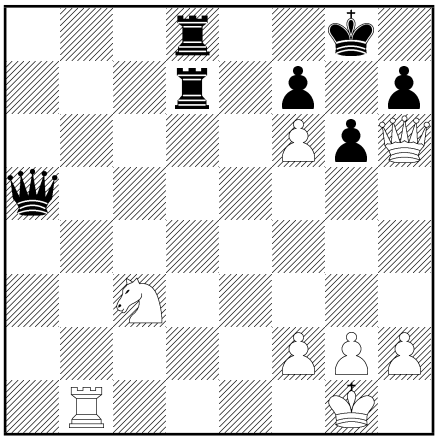

Black to play and mate in three moves.

712

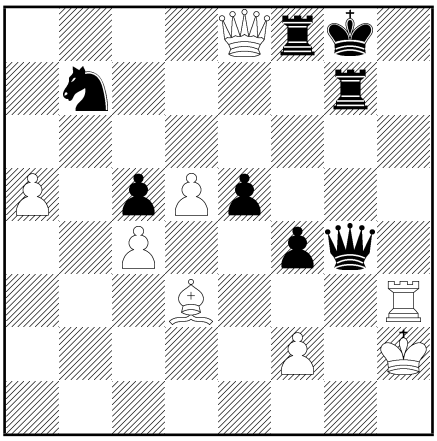

White to play and mate in three moves.

713

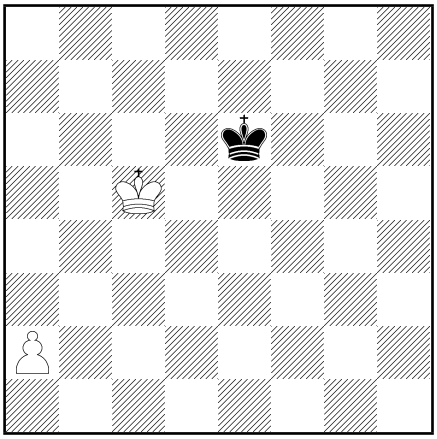

White to play and queen his pawn. Black to play and draw.

714

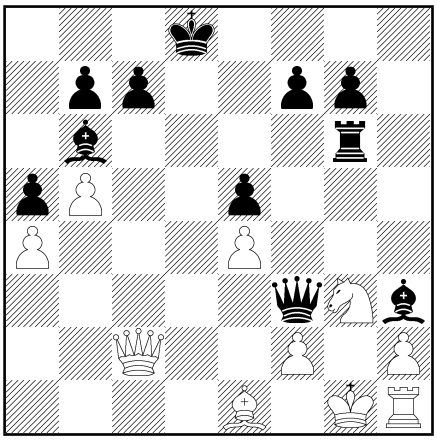

White to play and draw.

716

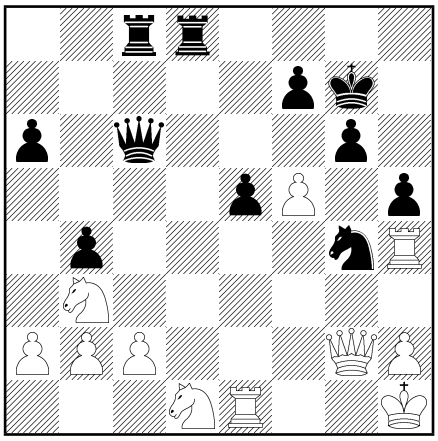

Black to play and win a piece.

715

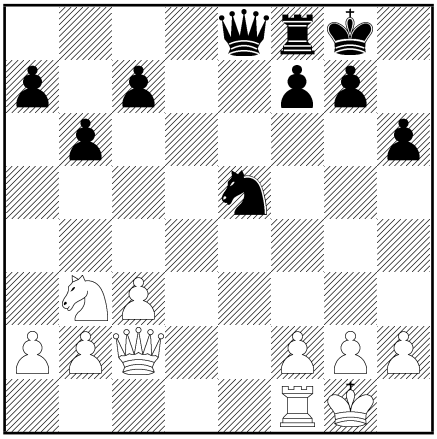

Is 1. Rf1-e1 a good move?

717

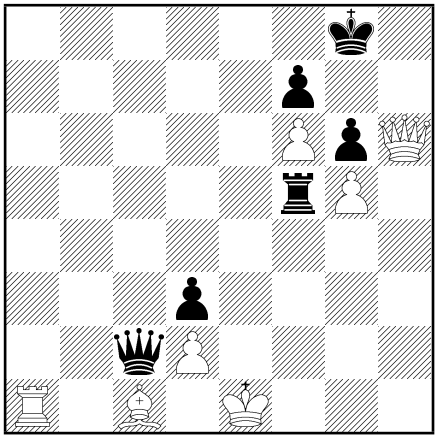

Black to play and mate in two moves.

718

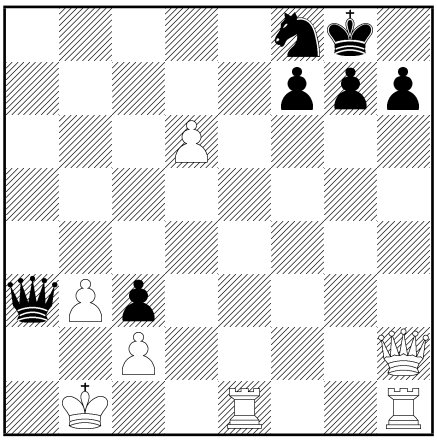

White to play and mate in four moves.

719

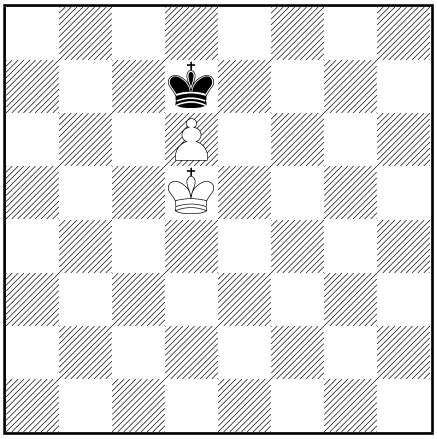

Show that the result should be a draw no matter who moves first.